Chromatic Intervals I

(Major, Minor, Perfect, Augmented and Diminished Intervals)

Name these intervals.

Use "M" for major intervals,
"m" for minor intervals,
"P" for perfect intervals,
"dim" for diminished intervals and
"Aug" for augmented intervals.

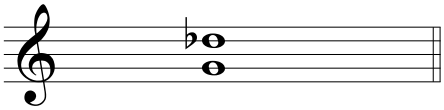

Example

dim 5

1

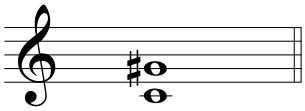

_____

2

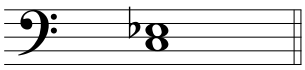

_____

3

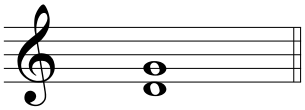

_____

4

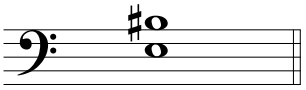

_____

5

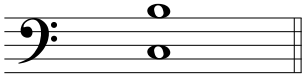

_____

6

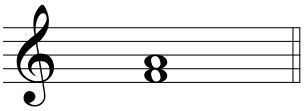

_____

7

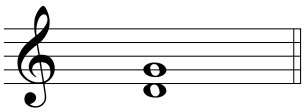

_____

8

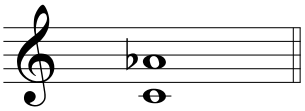

_____

9

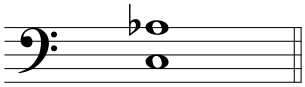

_____

10

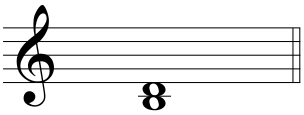

_____

11

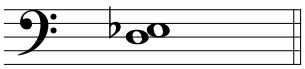

_____

12

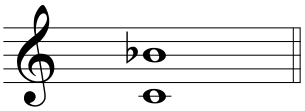

_____

13

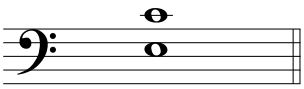

_____

14

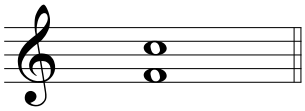

_____

15

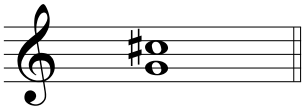

_____

16

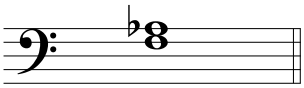

_____

17

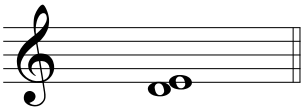

_____

18

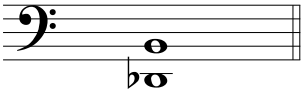

_____

19

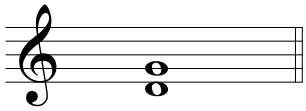

_____

20

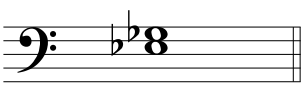

_____

21

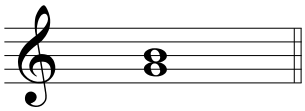

_____

22

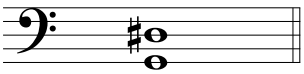

_____

23

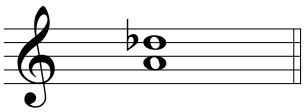

_____

24

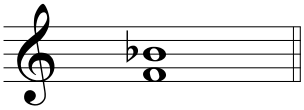

_____

Finale® Worksheets, Copyright © 2009 by MakeMusic, Inc.
MakeMusic grants permission to duplicate this worksheet for non-profit, educational use only, provided each copy includes this copyright notice.
Copies may not be sold or included in any materials offered for sale to the general public.

Chromatic Intervals II

(Major, Minor, Perfect, Augmented and Diminished Intervals)

Name these intervals.

Use "M" for major intervals,
"m" for minor intervals,
"P" for perfect intervals,
"dim" for diminished intervals and
"Aug" for augmented intervals.

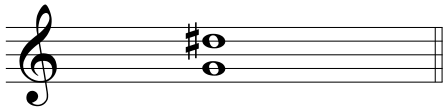

Example

Aug 5th

1

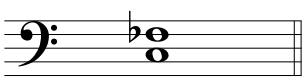

_____

2

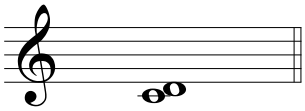

_____

3

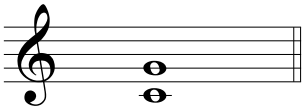

_____

4

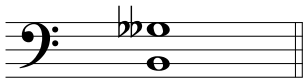

_____

5

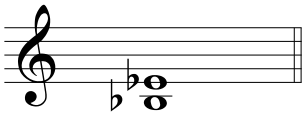

_____

6

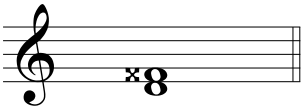

_____

7

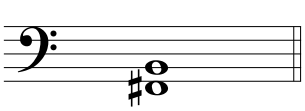

_____

8

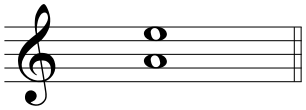

_____

9

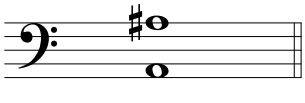

_____

10

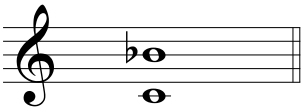

_____

11

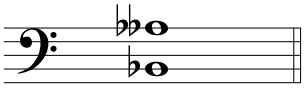

_____

12

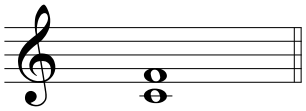

_____

13

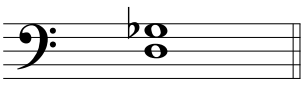

_____

14

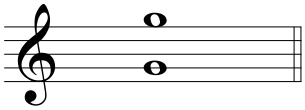

_____

15

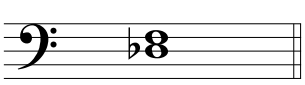

_____

16

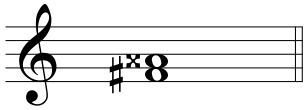

_____

17

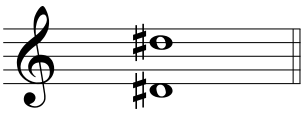

_____

18

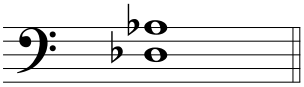

_____

19

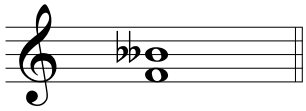

_____

20

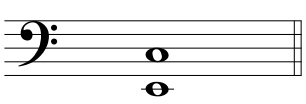

_____

21

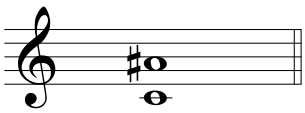

_____

22

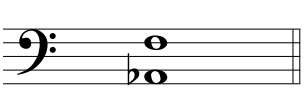

_____

23

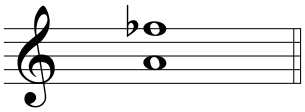

_____

24

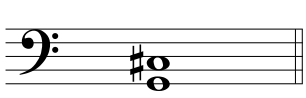

_____

Finale® Worksheets, Copyright © 2009 by MakeMusic, Inc.
MakeMusic grants permission to duplicate this worksheet for non-profit, educational use only, provided each copy includes this copyright notice.
Copies may not be sold or included in any materials offered for sale to the general public.

Chromatic Intervals III

(Major, Minor, Perfect, Augmented and Diminished Intervals)

Name these intervals.

Use "M" for major intervals,
"m" for minor intervals,
"P" for perfect intervals,
"dim" for diminished intervals and
"Aug" for augmented intervals.

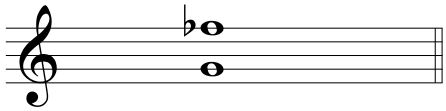

Example

dim 7

1

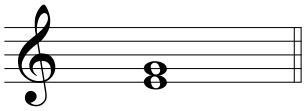

_____

2

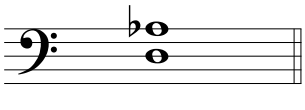

_____

3

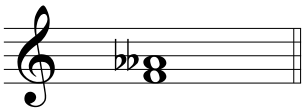

_____

4

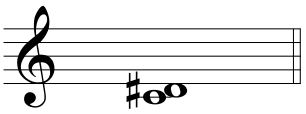

_____

5

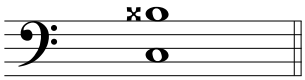

_____

6

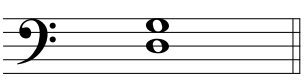

_____

7

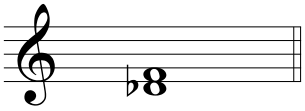

_____

8

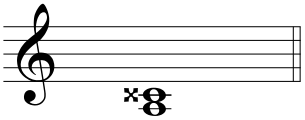

_____

9

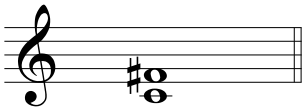

_____

10

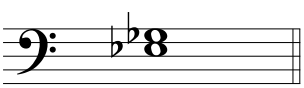

_____

11

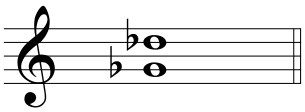

_____

12

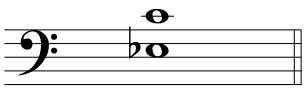

_____

13

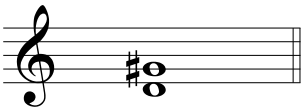

_____

14

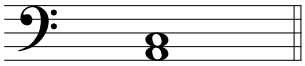

_____

15

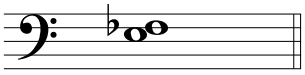

_____

16

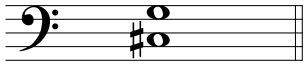

_____

17

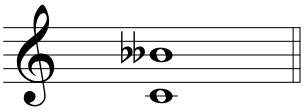

_____

18

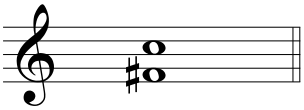

_____

19

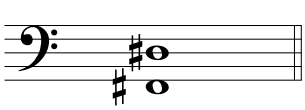

_____

20

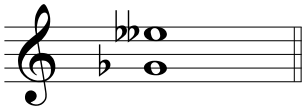

_____

21

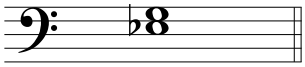

_____

22

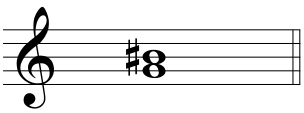

_____

23

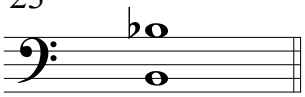

_____

24

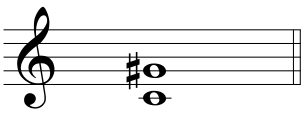

_____

Finale® Worksheets, Copyright © 2009 by MakeMusic, Inc.
MakeMusic grants permission to duplicate this worksheet for non-profit, educational use only, provided each copy includes this copyright notice.
Copies may not be sold or included in any materials offered for sale to the general public.

Chromatic Intervals IV

(Major, Minor, Perfect, Augmented and Diminished Intervals)

Write the note above the given note which completes the interval.

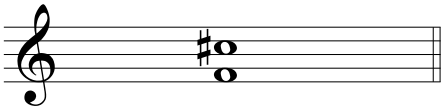

Example

Aug 5

1

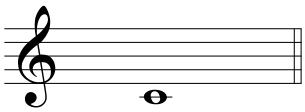

M6

2

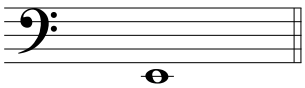

M7

3

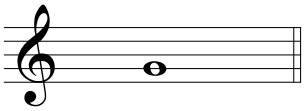

m7

4

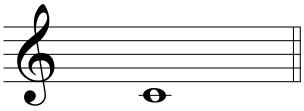

dim 5

5

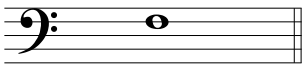

m3

6

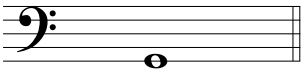

dim 4

7

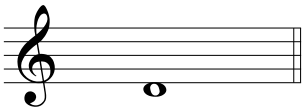

M6

8

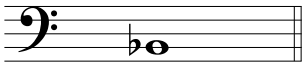

P8

9

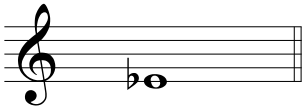

M3

10

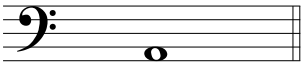

Aug 5

11

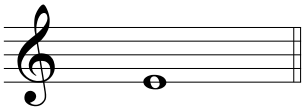

m6

12

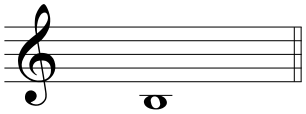

M6

13

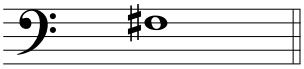

M2

14

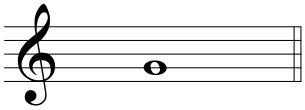

m2

15

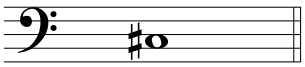

m3

16

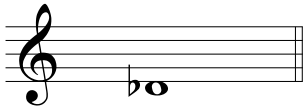

m7

17

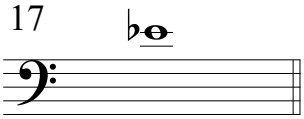

M3

18

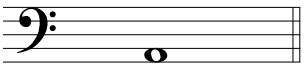

Aug 4

19

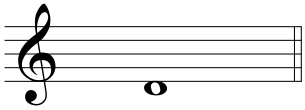

P5

20

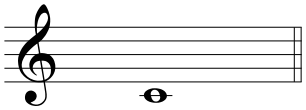

Aug 8

21

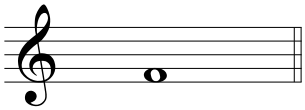

P4

22

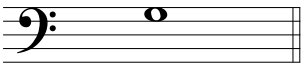

M2

23

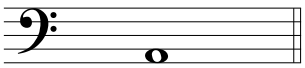

m3

24

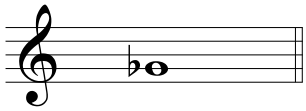

M3

Finale® Worksheets, Copyright © 2009 by MakeMusic, Inc.
MakeMusic grants permission to duplicate this worksheet for non-profit, educational use only, provided each copy includes this copyright notice.
Copies may not be sold or included in any materials offered for sale to the general public.

Chromatic Intervals V

(Major, Minor, Perfect, Augmented and Diminished Intervals)

Complete these intervals by writing a note above the given note.

Example

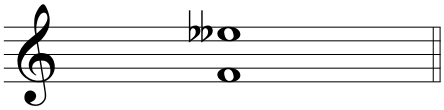

dim 7

1

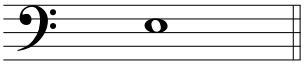

Aug 3

2

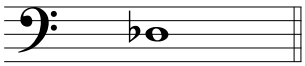

M3

3

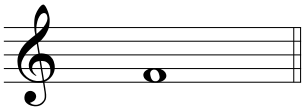

m6

4

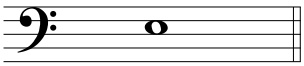

dim 7

5

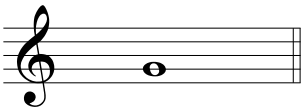

Aug 5

6

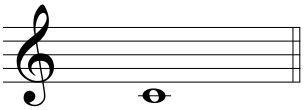

m7

7

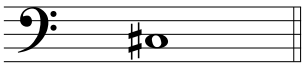

M3

8

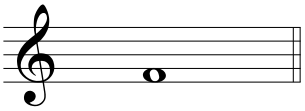

Aug 7

9

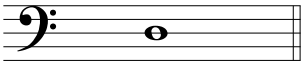

dim 5

10

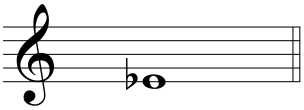

M6

11

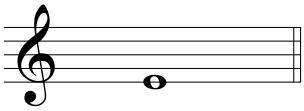

Aug 5

12

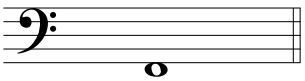

dim 4

13

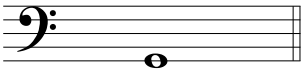

M7

14

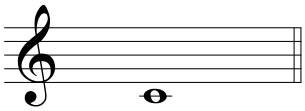

Aug 5

15

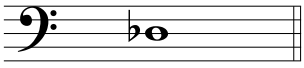

m6

16

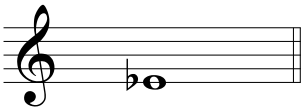

P4

17

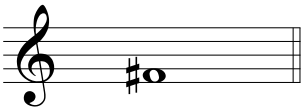

m7

18

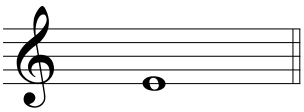

dim 8

19

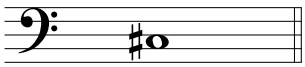

dim 3

20

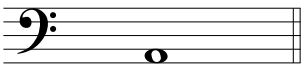

Aug 6

21

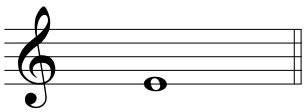

Aug 2

22

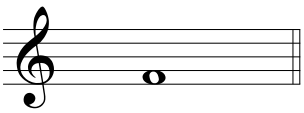

dim 6

23

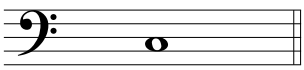

M7

24

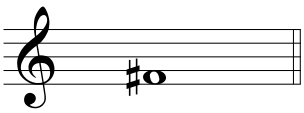

M6

Finale® Worksheets, Copyright © 2009 by MakeMusic, Inc.
MakeMusic grants permission to duplicate this worksheet for non-profit, educational use only, provided each copy includes this copyright notice.
Copies may not be sold or included in any materials offered for sale to the general public.

Chromatic Intervals VI

(Major, Minor, Perfect, Augmented and Diminished Intervals)

Write the note above the given note which completes the interval.

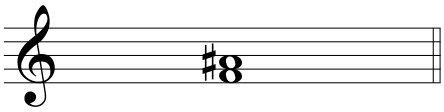

Example

Aug 3

1

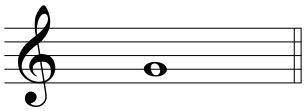

dim 5

2

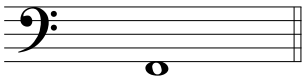

m7

3

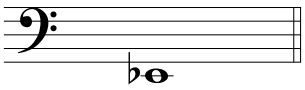

Aug 7

4

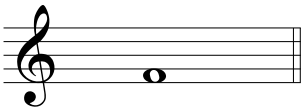

Aug 6

5

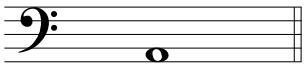

dim 4

6

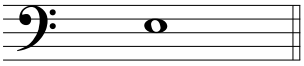

P4

7

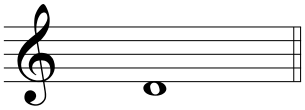

M6

8

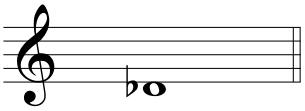

m3

9

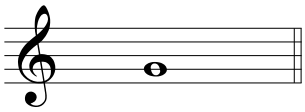

Aug 3

10

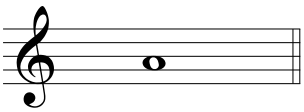

m6

11

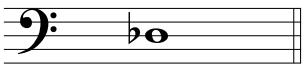

Aug 8

12

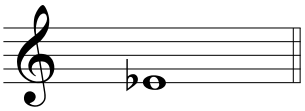

P4

13

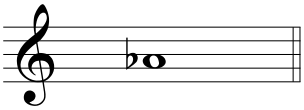

m7

14

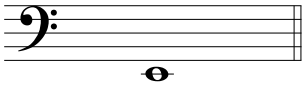

dim 8

15

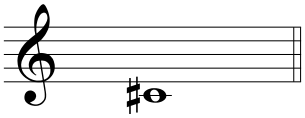

m3

16

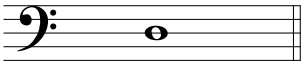

M6

17

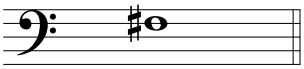

P5

18

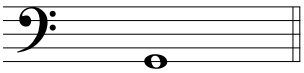

Aug 2

19

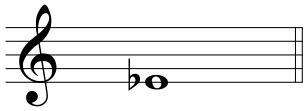

dim 2

20

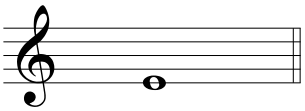

M7

21

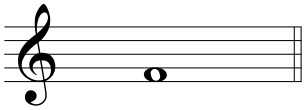

Aug 5

22

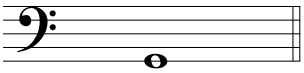

m7

23

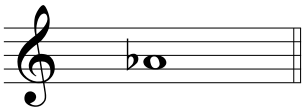

Aug 4

24

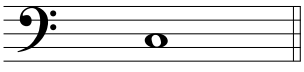

dim 3

Finale® Worksheets, Copyright © 2009 by MakeMusic, Inc.
MakeMusic grants permission to duplicate this worksheet for non-profit, educational use only, provided each copy includes this copyright notice.
Copies may not be sold or included in any materials offered for sale to the general public.